Measure length (cm)

1

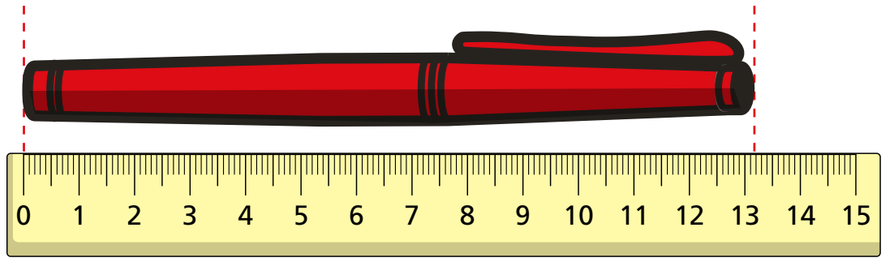

How long is the pen to the nearest centimetre?

The pen is ☐ cm long.

2

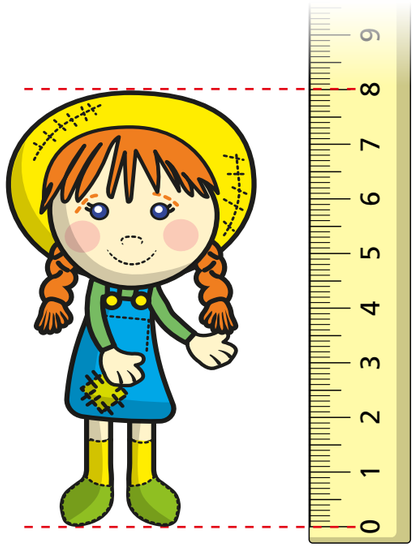

How tall is the doll to the nearest centimetre?

☐ cm

3 Use a ruler to draw the lines.

a) 12 cm long

b) 7 cm long

c) 8 cm long

4

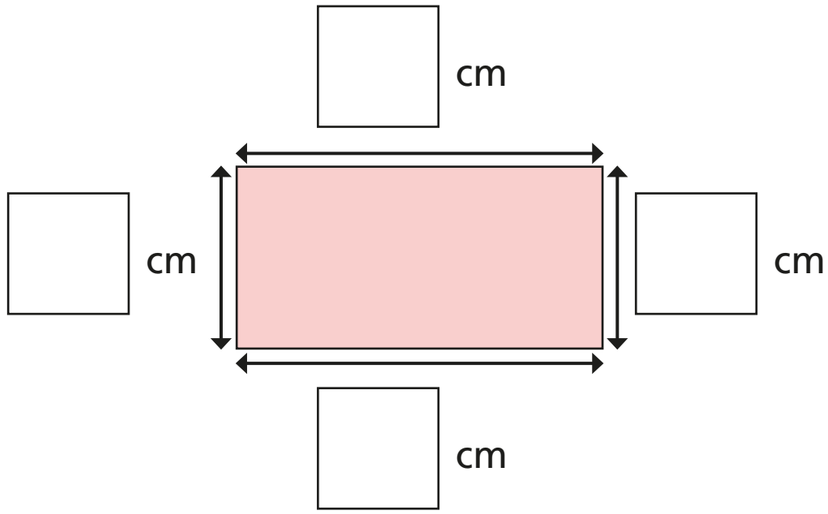

How long is each side to the nearest centimetre?

Measure and label the rectangle.

© White Rose Maths 2019

5

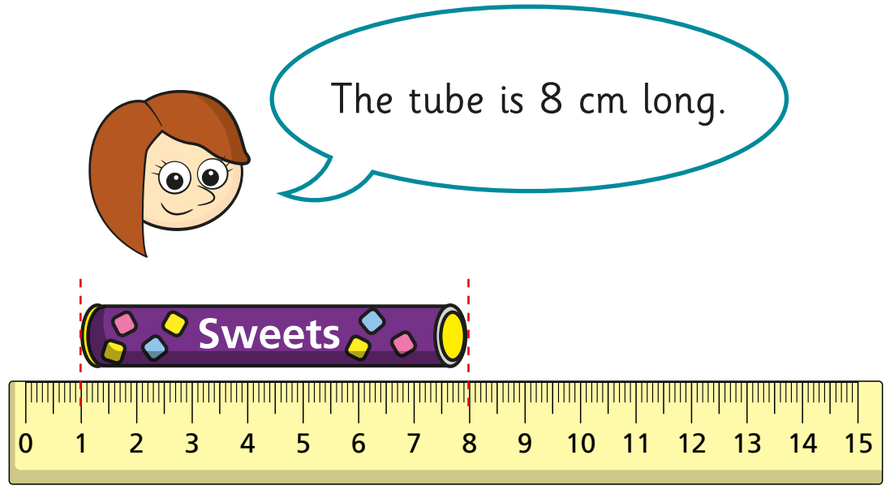

Rosie measures the length of a tube of sweets.

a) Do you agree with Rosie? _____

Talk about it with a partner.

b)

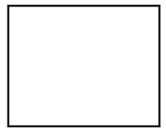

How long is the tube to the nearest centimetre?

cm

6

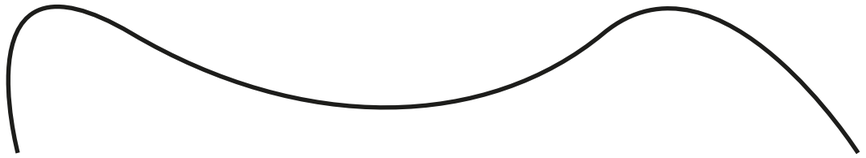

You cannot use a ruler to measure the line.

Why not? How could you measure it?

7 **a)** Draw a line that is between 6 cm and 9 cm long.

b)

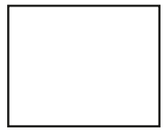

How long is your line to the nearest centimetre?

cm

8

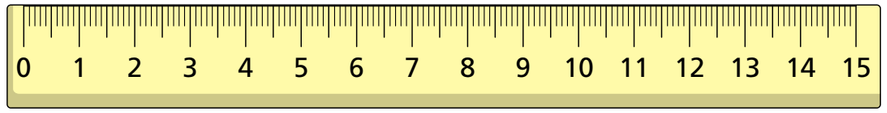

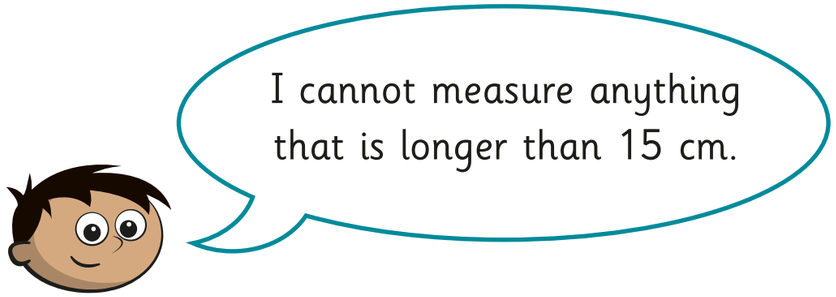

Amir has a 15 cm ruler.

Is Amir correct? _____

How could he measure an object longer than 15 cm?

Talk to a partner.

© White Rose Maths 2019